2001 NASS Rules Test Name _____ (9 pts.)
This is an open-book take-home test. Racing Rules for Sailing 2001-2004 should be used for this test.

SECTION IV

Has BLACK fully complied with the rules? Give the specific rule that applies (3 pts. each)

20. YES NO Rule _____

21. YES NO Rule _____

22. YES NO Rule _____

23. YES NO Rule _____

24. YES NO Rule _____

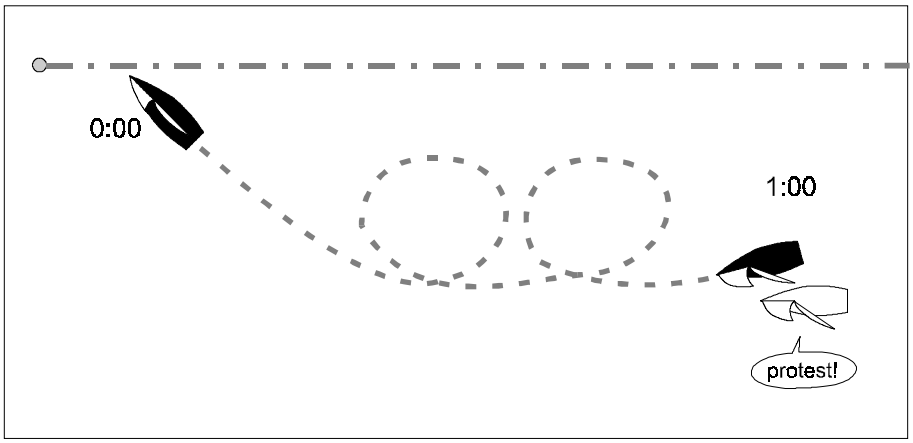

20.

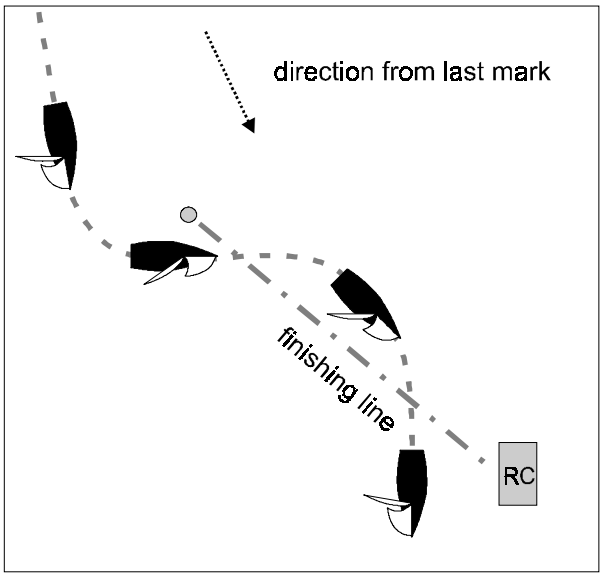

21.

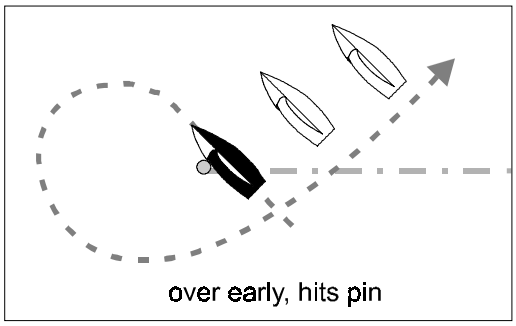

23.

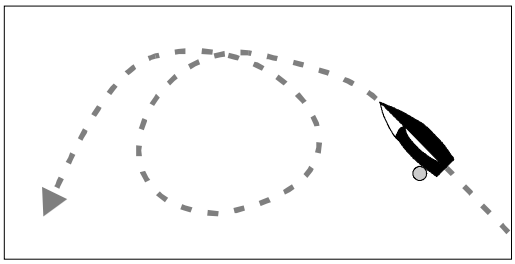

22.

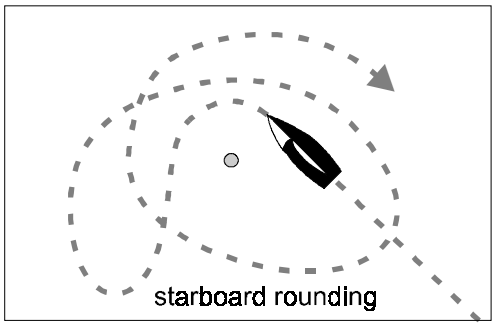

24.

SECTION V

Is BLACK required to give WHITE room? Give the specific rule that applies. (3 pts. each)

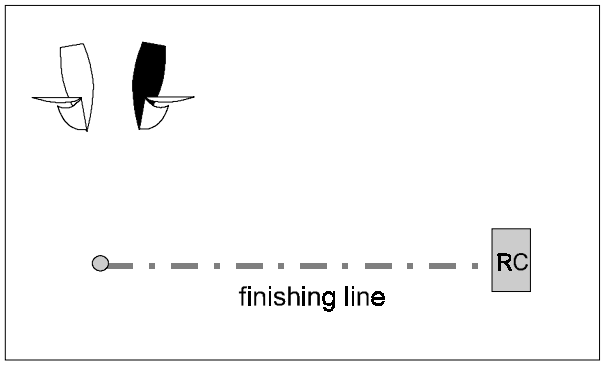

25. YES NO Rule _____

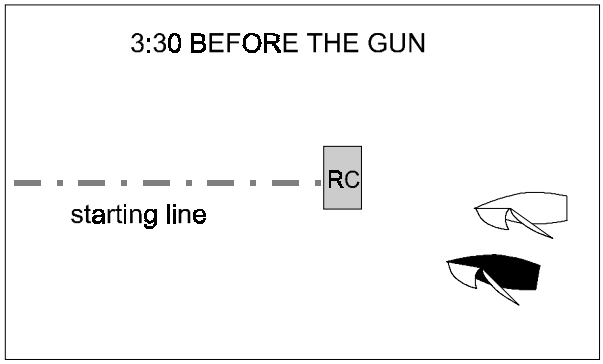

26. YES NO Rule _____

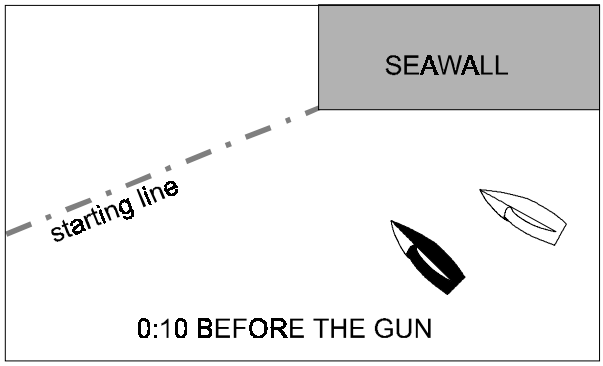

27. YES NO Rule _____

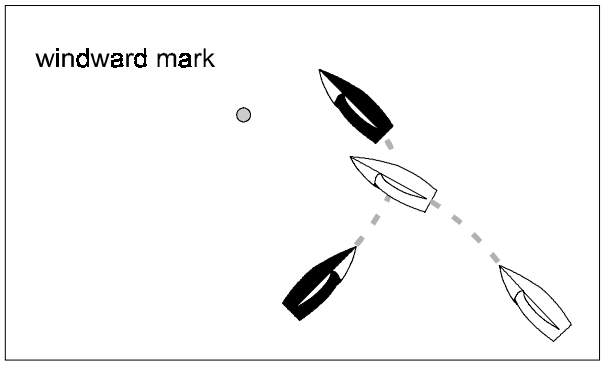

28. YES NO Rule _____

SECTION VI

29.

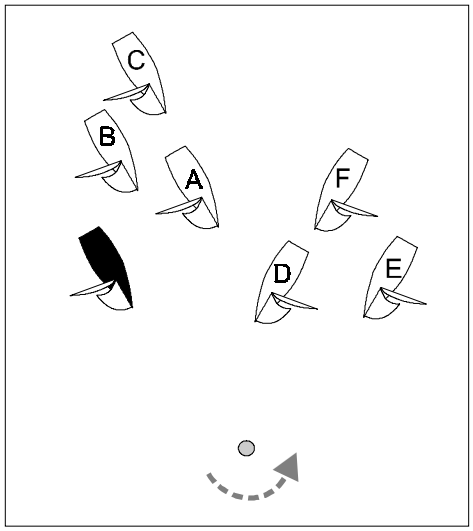

For each boat A-F, indicate whether BLACK must give them room, keep clear or that they are not overlapped with BLACK. (6 pts.)

A	Give room	Keep clear	Not overlapped
B	Give room	Keep clear	Not overlapped
C	Give room	Keep clear	Not overlapped
D	Give room	Keep clear	Not overlapped
E	Give room	Keep clear	Not overlapped
F	Give room	Keep clear	Not overlapped

30.

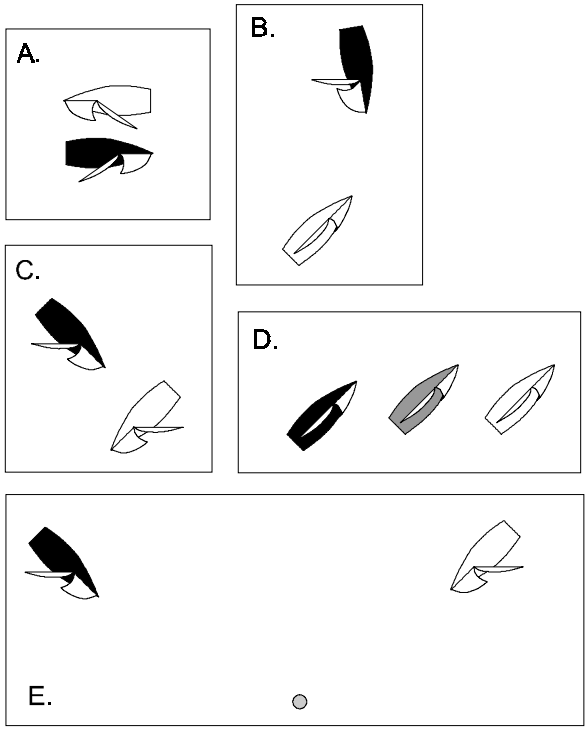

In each scenario, indicate whether or not BLACK is overlapped with WHITE. (5 pts.)

A	Overlapped	Not overlapped
B	Overlapped	Not overlapped
C	Overlapped	Not overlapped
D	Overlapped	Not overlapped
E	Overlapped	Not overlapped